Policz, ile owiec znajduje się w każdej zagrodzie.
Odpowiedź wpisz w wykropkowane miejsce.

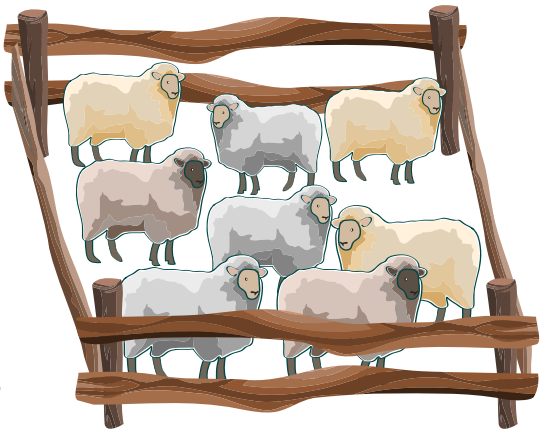

....

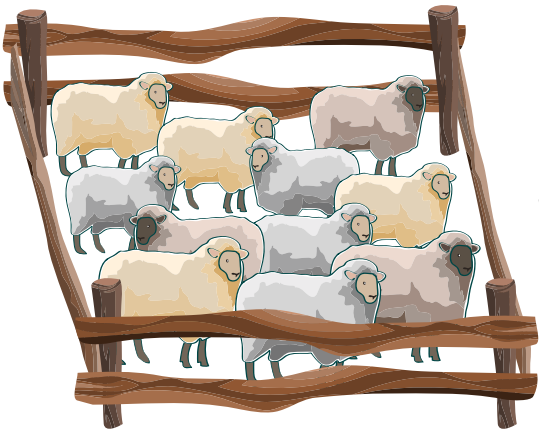

....

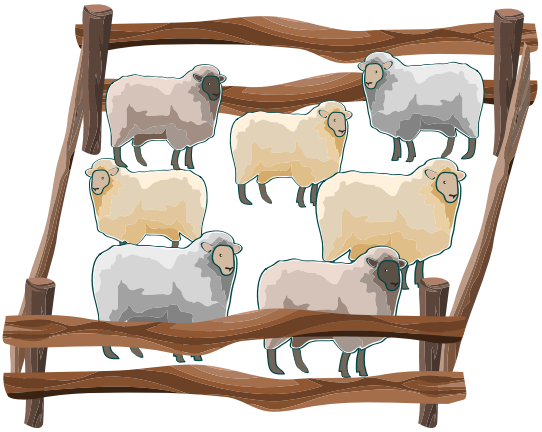

....

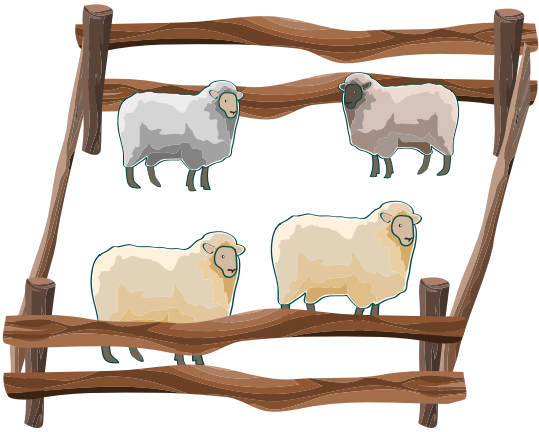

....

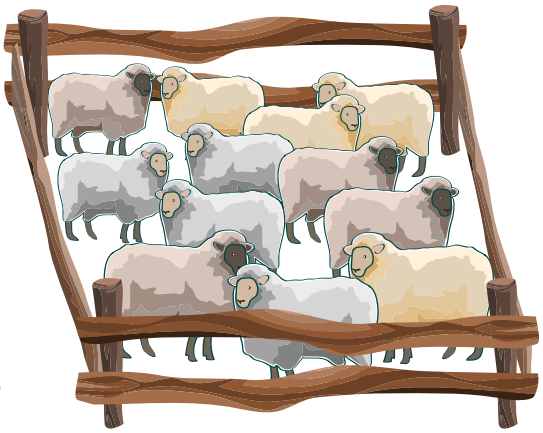

....

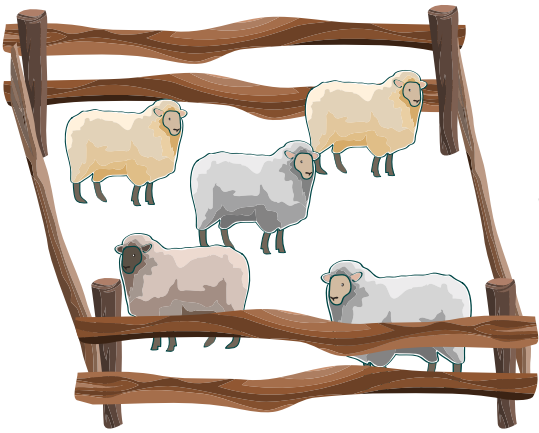

....